Making New Shapes Using Pattern Blocks - 1

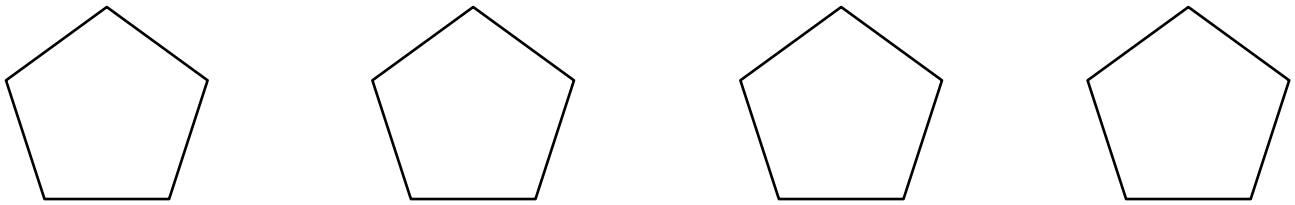

Give 4 ways you can make the following pentagons using pattern blocks.

Way 1 **Way 2** **Way 3** **Way 4**

Shapes	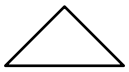	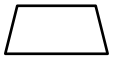	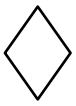	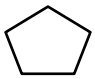
Way 1				
Way 2				
Way 3				
Way 4				

Making New Shapes Using Pattern Blocks - 2

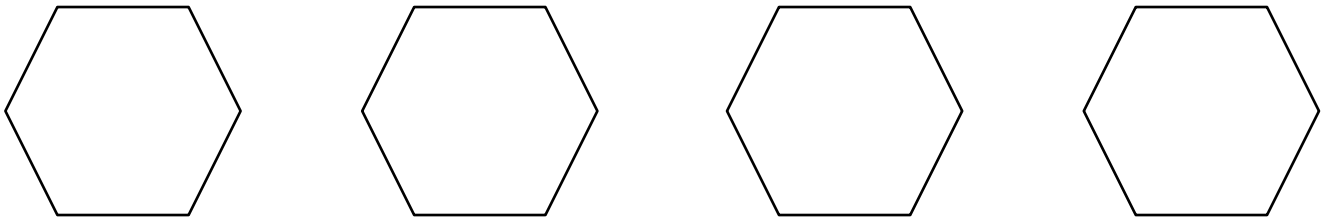

Give 4 ways you can make the following hexagons using pattern blocks.

Way 1 **Way 2** **Way 3** **Way 4**

Shapes	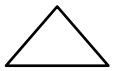	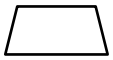	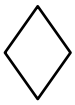	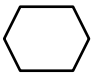
Way 1				
Way 2				
Way 3				
Way 4				